1.

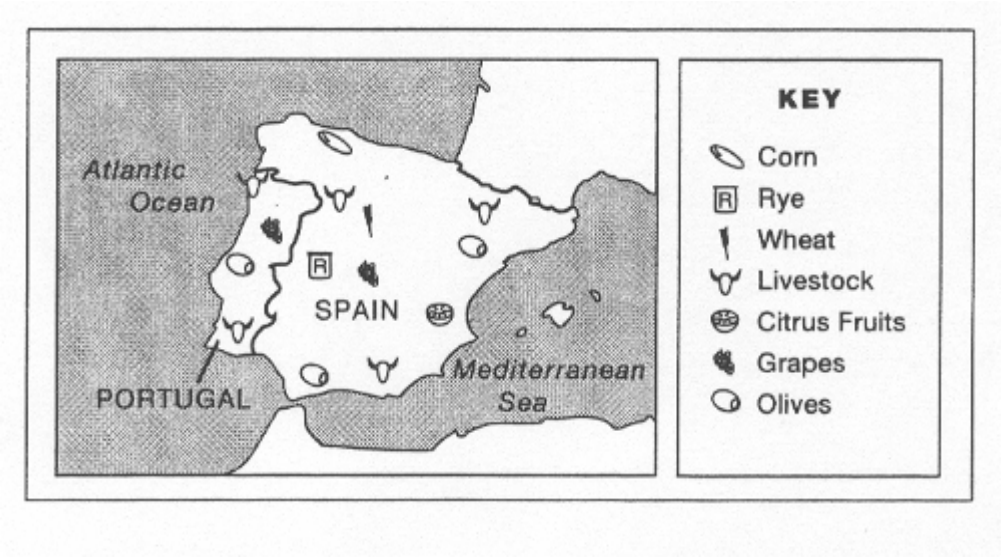

Use the map and key below to answer number 1.

Given the resources of Spain and Portugal, which agricultural products would Portugal most likely import from Spain?

a. ○ Olives and corn
b. ○ Grapes and olives
c. ○ Livestock and grapes
d. ○ Citrus fruits and wheat

2. **Excessive cutting down of trees is threatening the ecology of which region?**

a. ○ Canadian Shield
b. ○ Australian Outback
c. ○ Brazilian Rainforests
d. ○ European Plain

3.

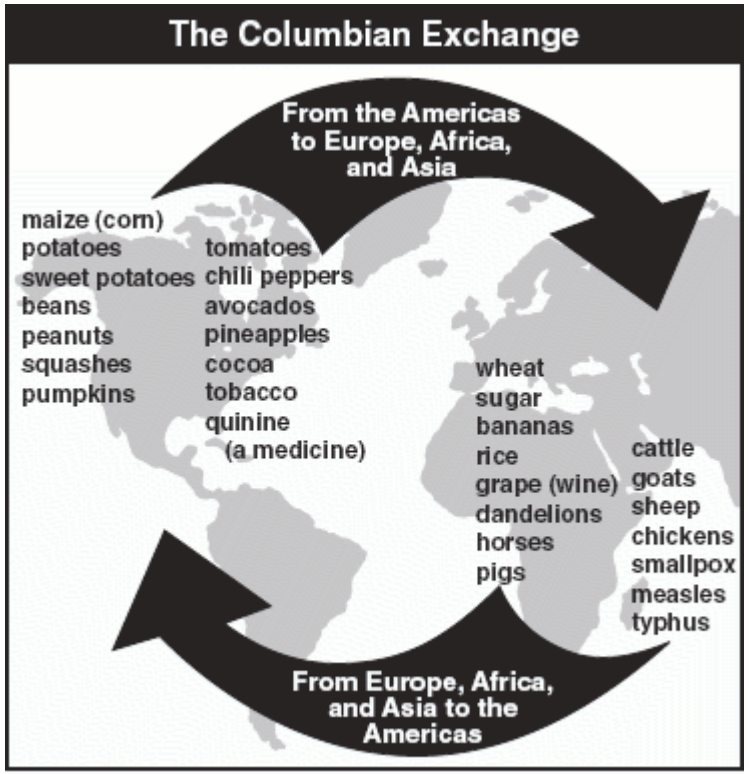

Base your answer to question 6 on the illustration below and on your knowledge of social studies.

Source: *Guide to the Essentials of World History*, Prentice Hall (adapted)

A conclusion best supported by this illustration is that the Columbian Exchange

a. ○ increased the isolation between Europe and the Americas

b. ○ ended the slave trade in the Eastern Hemisphere

c. ○ led to the spread of disease to the natives of the Americas

d. ○ resulted in a decrease in trade between North America and Europe

4. What is one reason for the cultural diversity in Latin America and the Caribbean?

a. ○ importation of Aborigine slaves.
b. ○ migration of peoples from Asia.
c. ○ conquest of the Aztecs by the Mayans.
d. ○ intermarriage of European settlers and indigenous peoples.

5. Which of the following is a form of government in which one person possesses unlimited power?

a. ○ communist
b. ○ oligarchy
c. ○ representative democracy
d. ○ autocratic

6. In a country with a parliamentary democracy, who elects the executive leader of the government?

a. ○ the people
b. ○ the legislature
c. ○ the Supreme Court
d. ○ the ruling family

7. In which form of government is the power is divided between one central and several regional authorities, such as the government of Australia?

a. ○ Anarchy

b. ○ Confederation

c. ○ Federal

d. ○ Autocratic

8.

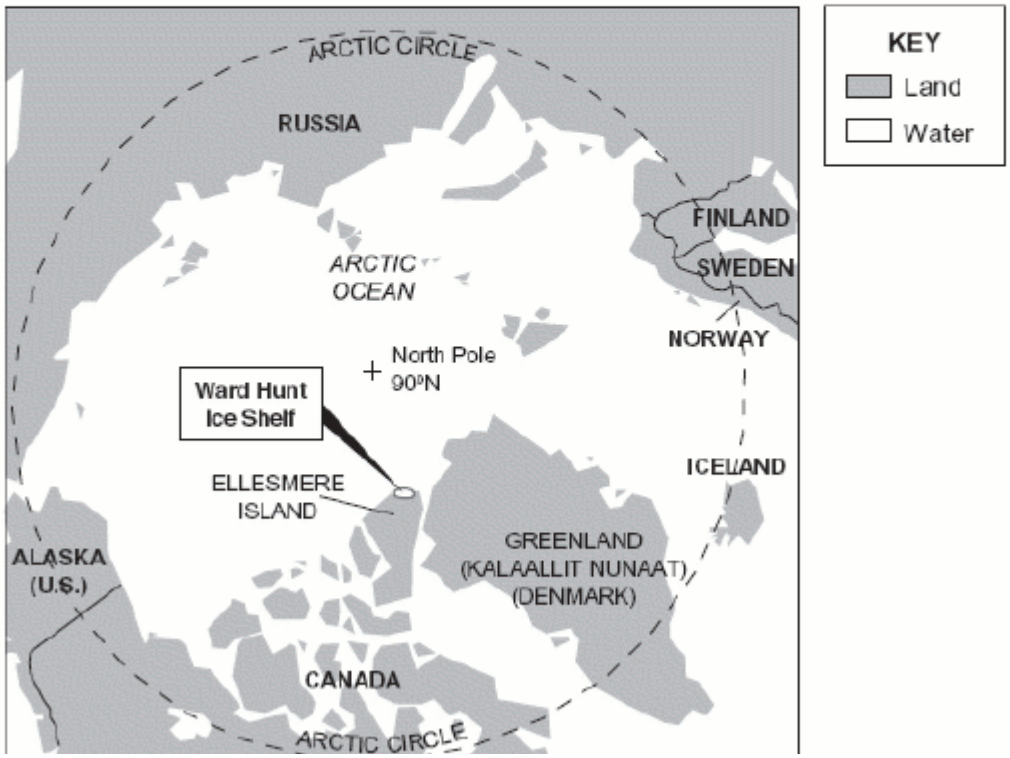

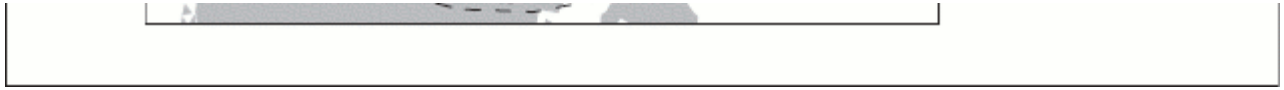

ARCTIC WARMING

The Arctic region is warming up. In 2003, the Ward Hunt Ice Shelf, a 3,000-year-old sheet of Arctic ice, split into two main parts. The ice shelf covered an area roughly one-seventh the size of Rhode Island. This event has raised new concerns about global warming.

Many of Russia's rivers empty into the Artic Ocean. What is the main reason these rivers are *NOT* usually used for transporting goods?

a. ○ The rivers are frozen in the summer months.

b. ○ The rivers empty into an ocean that is frozen for much of the year.

c. ○ There are no natural resources along these rivers which could be shipped.

d. ○ The government of the former Soviet Union did not want ships in the Artic.